Name _____

Transformational Geometry Test

A)

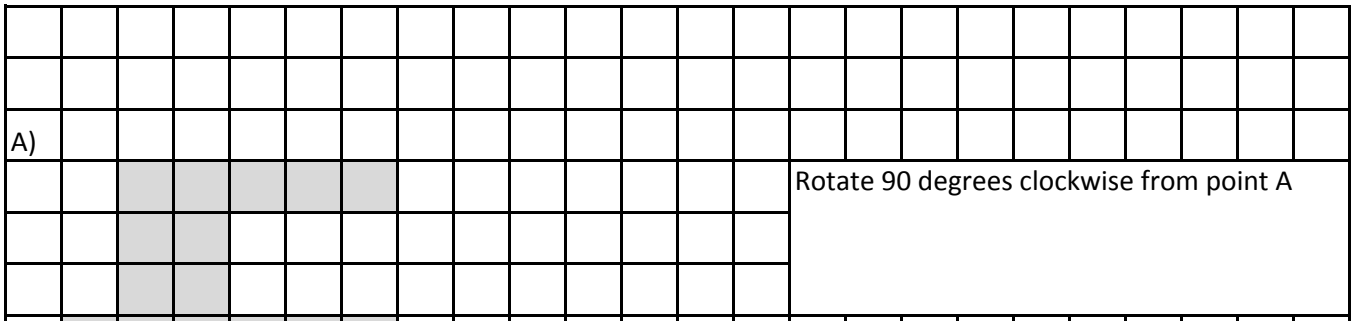

B)

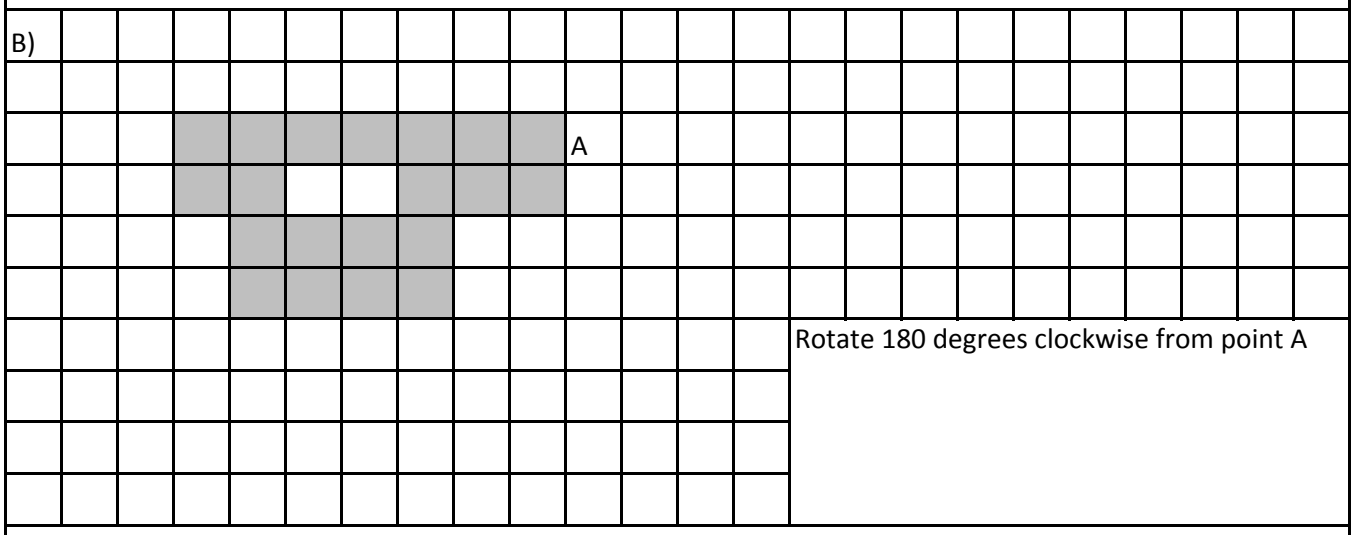

C)

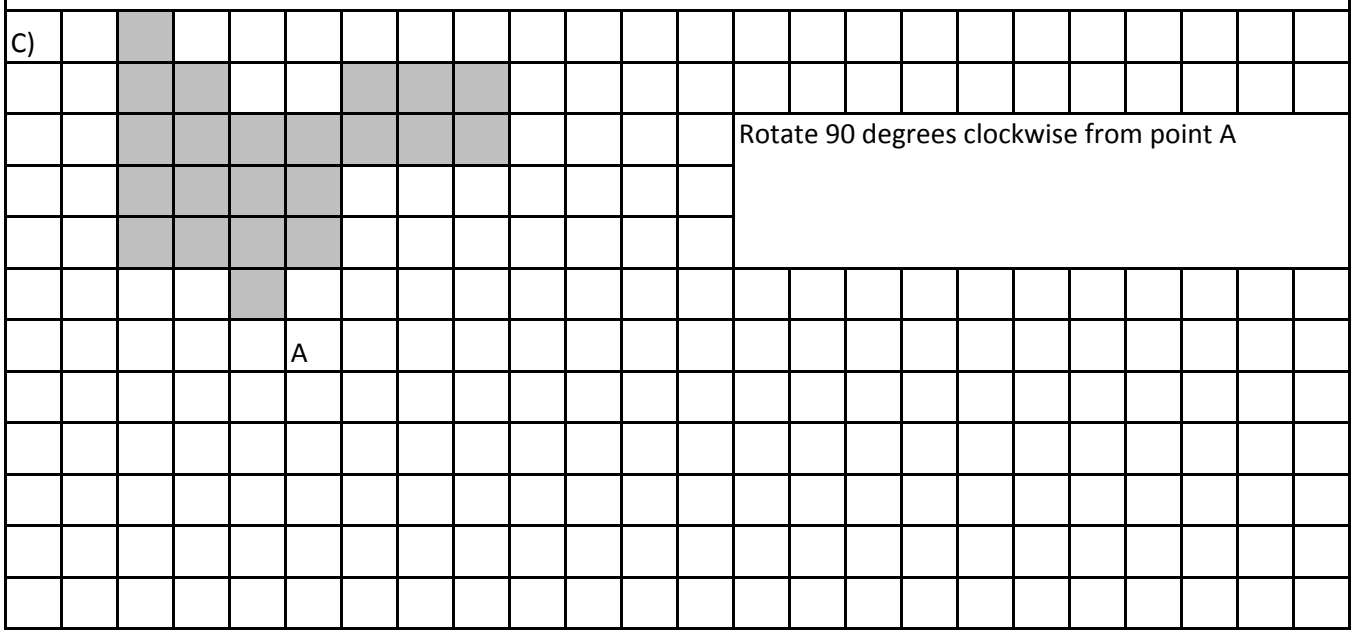

A)

Translate 3 down and 9 right

B)

Translate 5 down and 9 left

C)

Translate 4 up and 11 left

Reflections

D)

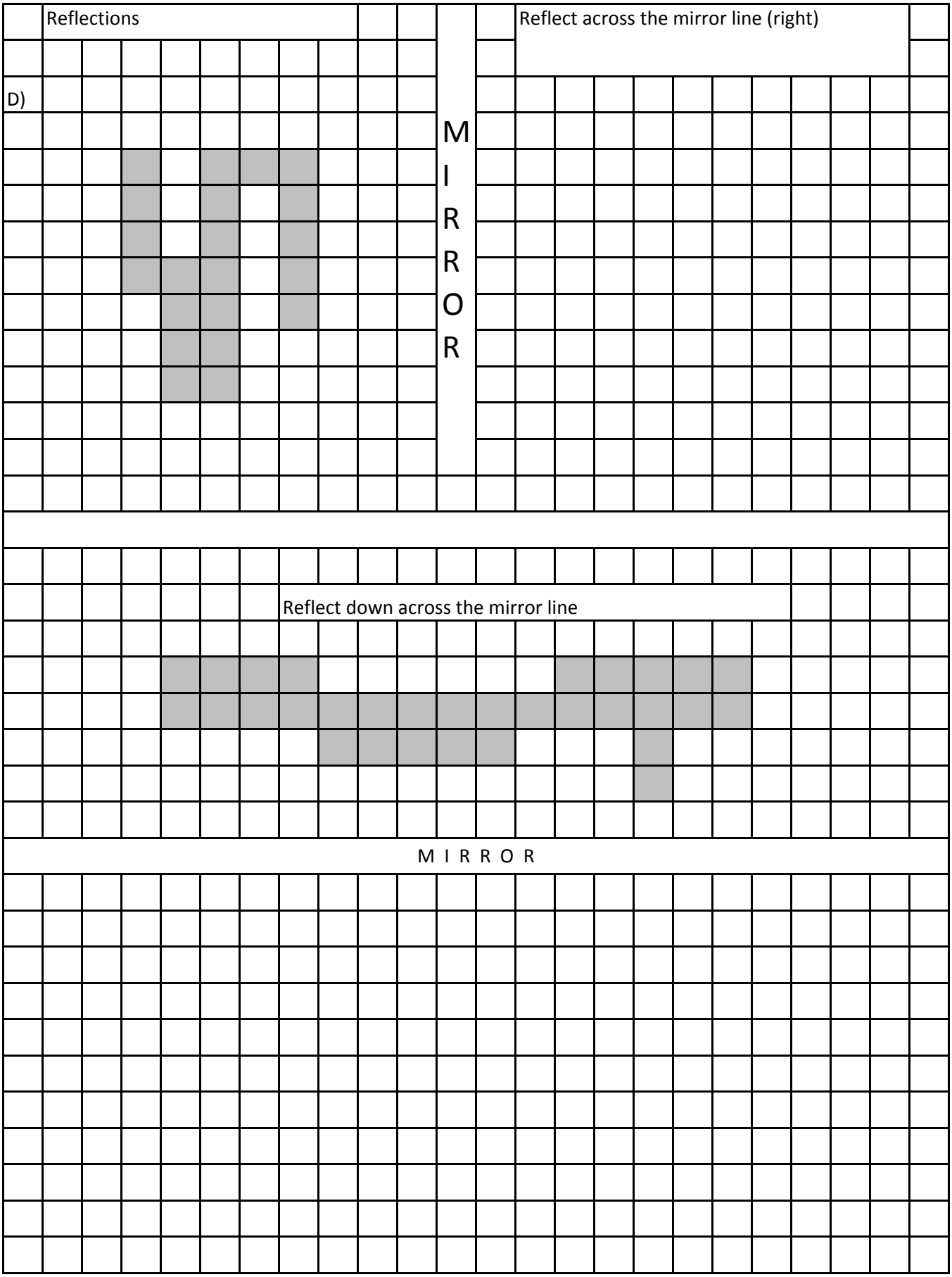

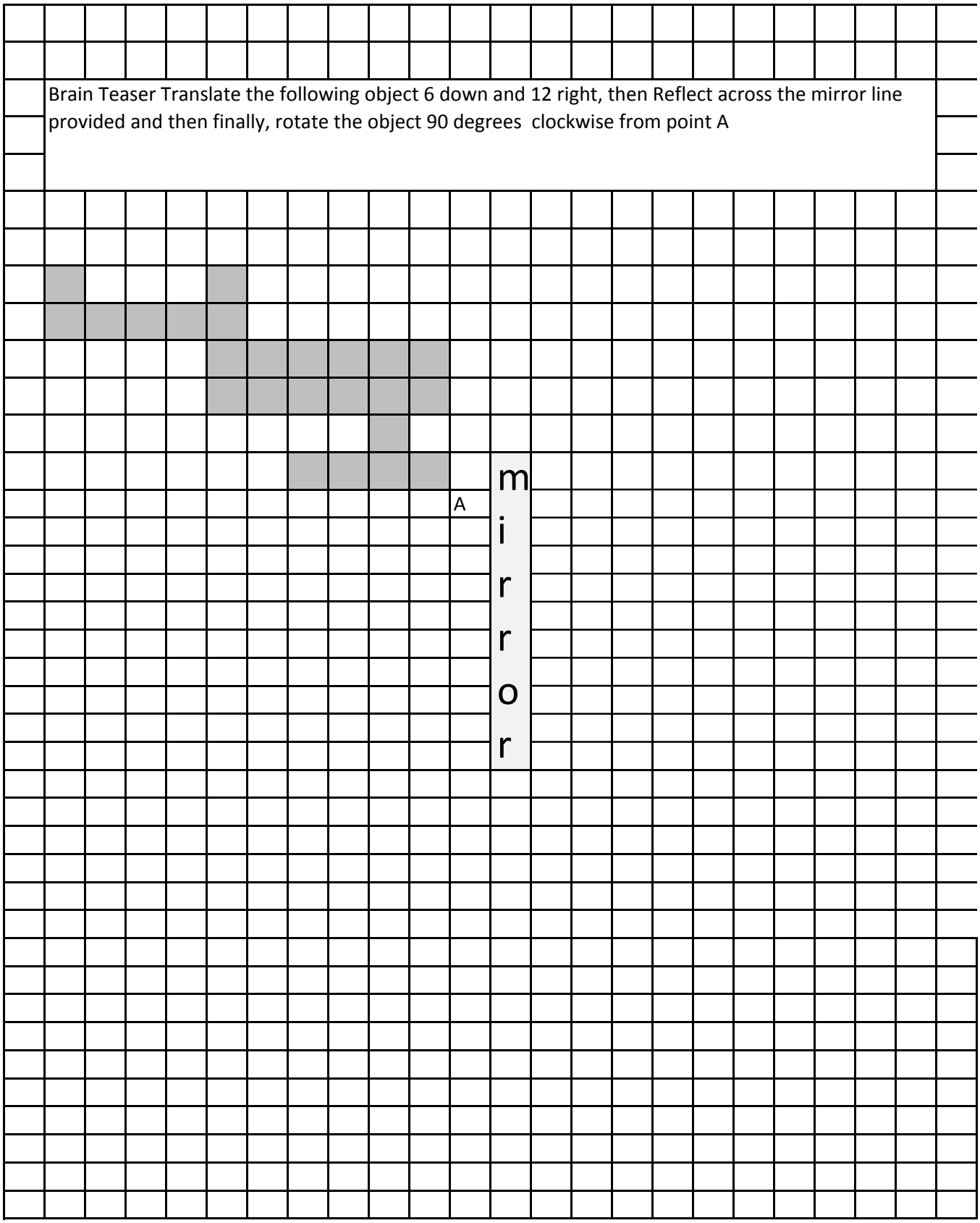

Brain Teaser Translate the following object 6 down and 12 right, then Reflect across the mirror line provided and then finally, rotate the object 90 degrees clockwise from point A